Clase 16

Matemática
1° Básico
2021

Profesora: Carola Espinosa
carola.espinosa@colegiocrisol.cl

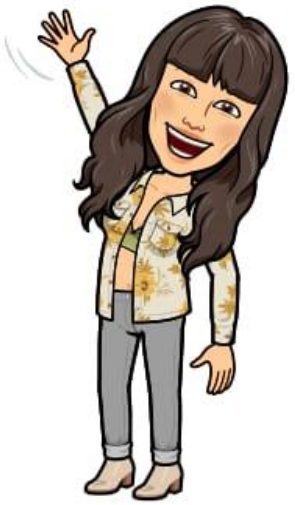

Objetivos de Aprendizaje

*Emplear números, para contar, identificar, cuantificar y comparar cantidades hasta el 20 e indicar orden oposición de algún elemento en situación cotidianas o juegos. OA 6

Inicio

Recordemos y pensemos….

¿Qué números hemos visto?

¿Cuántos elementos ves en la imágenes?

Cuenta los elementos

Cuadernillo Matemática

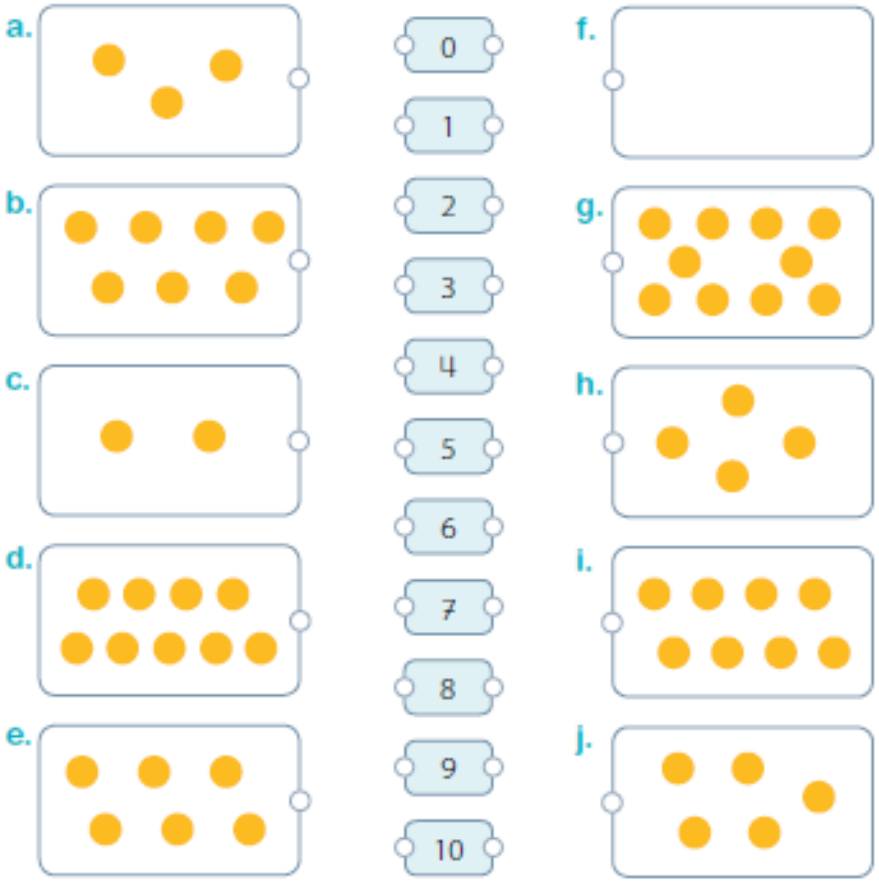

1 Relaciona.

DESARROLLO

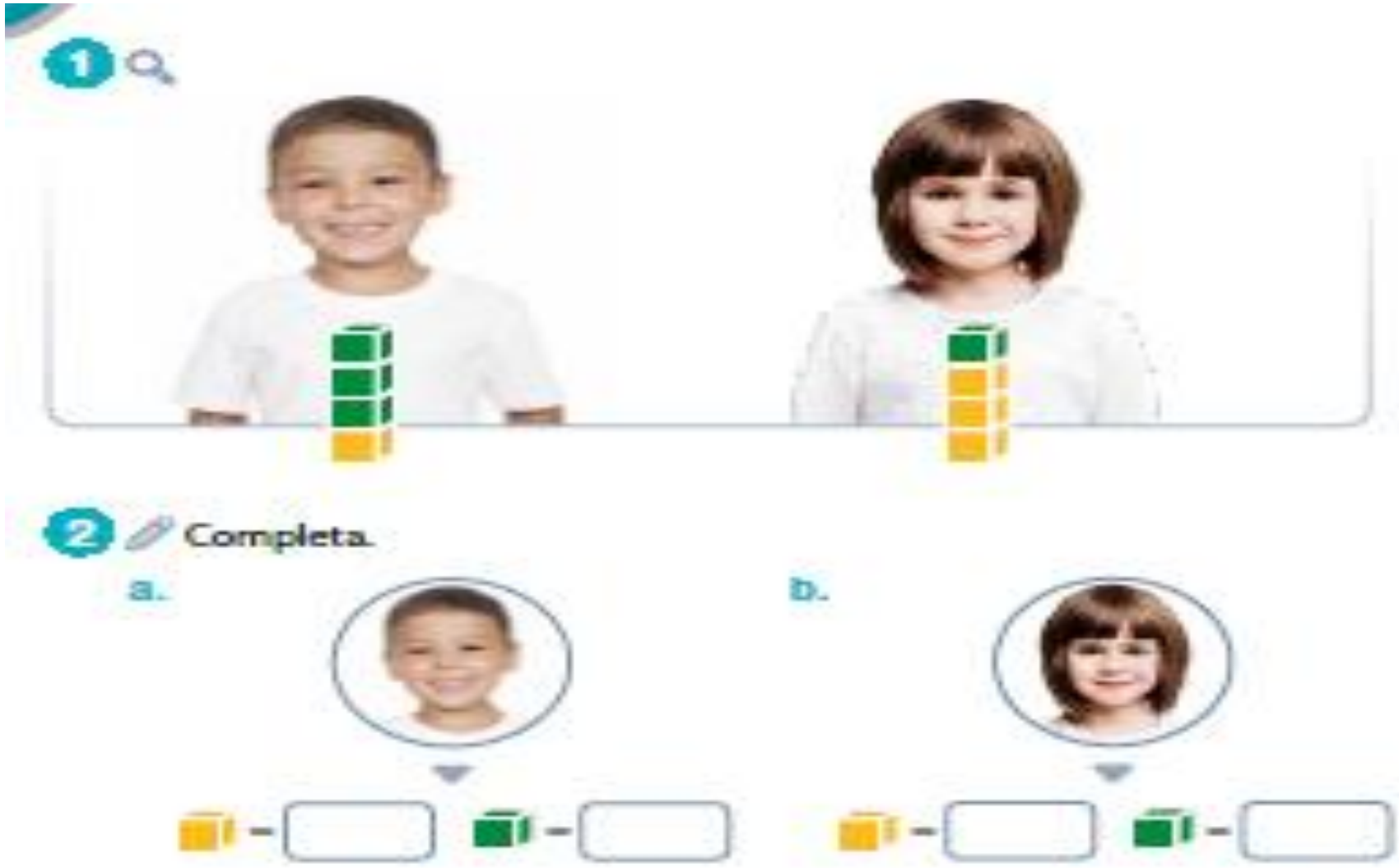

3 ¿Qué número formaron?

a.

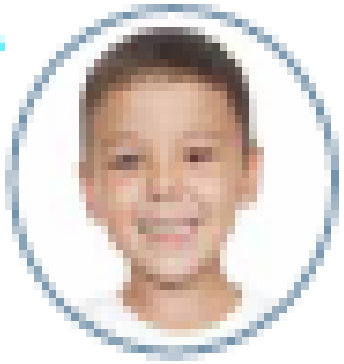

b.

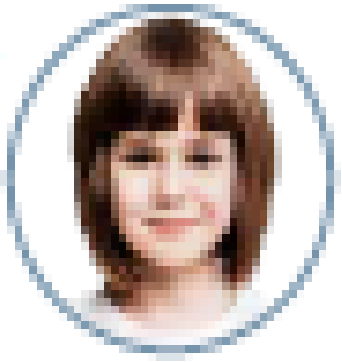

¡Formemos números!

1

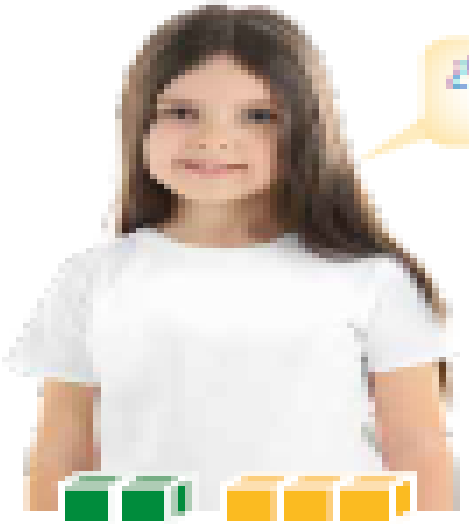

5 es ____ y ____.

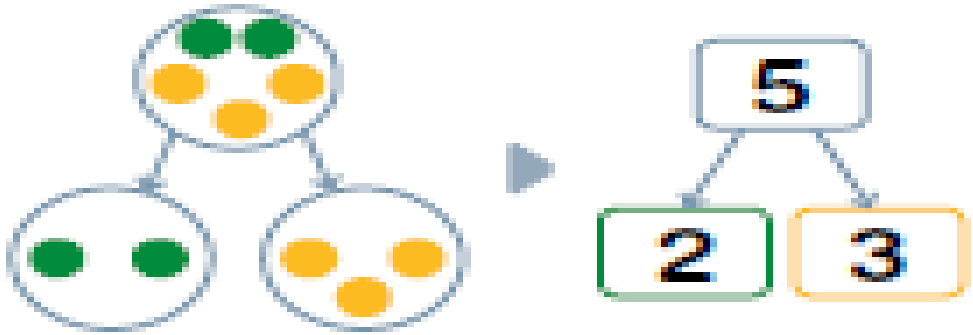

Descomponer:

2 Completa.

a.

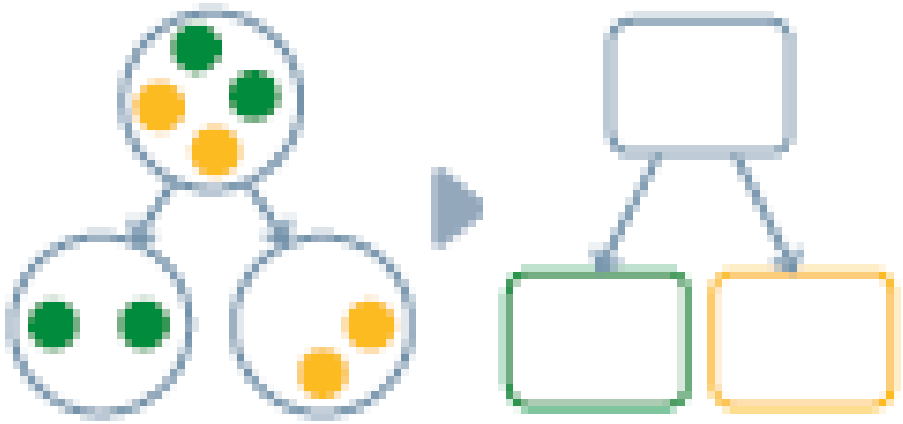

b.

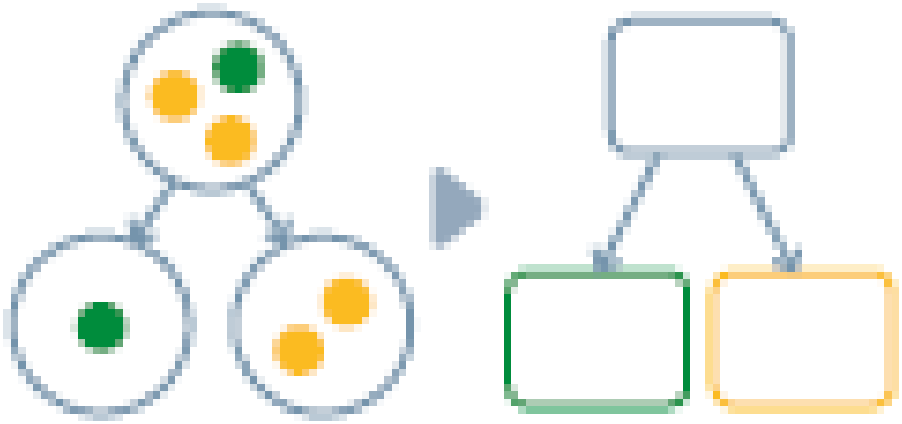

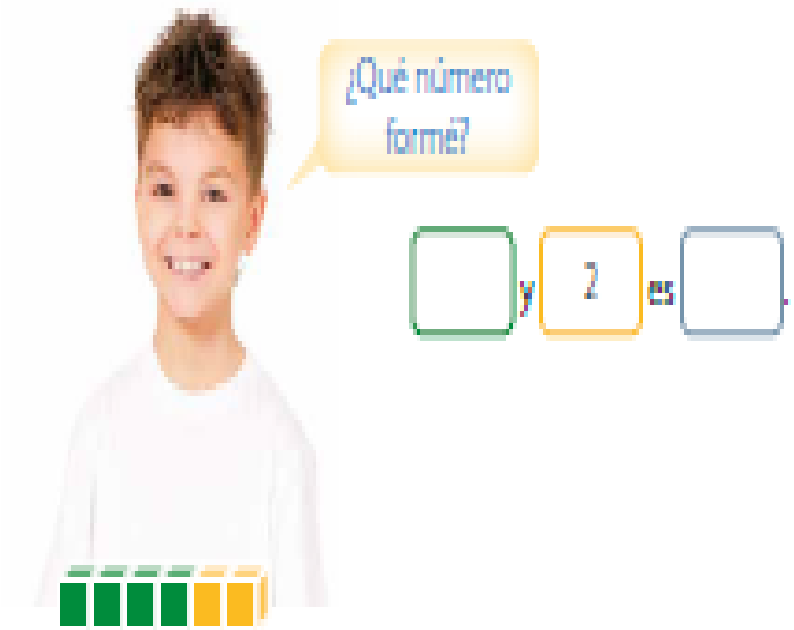

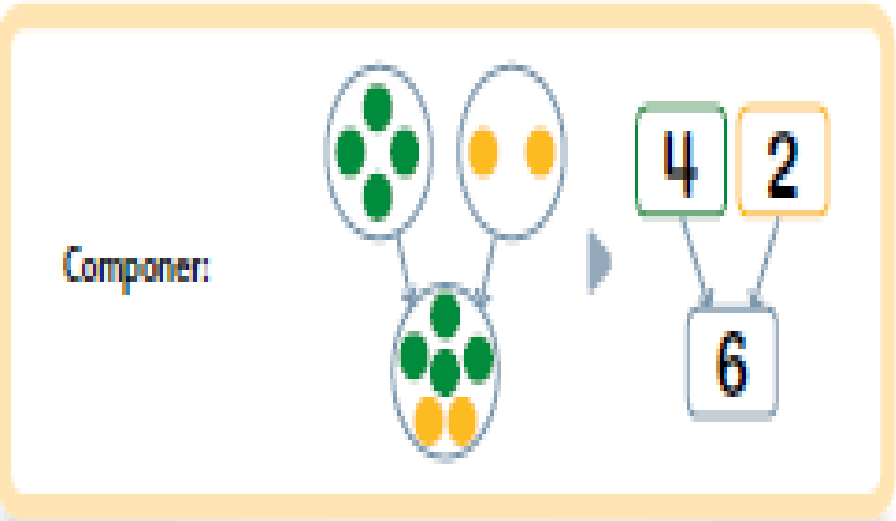

¿Qué número formé?
y
2
es

Componer:
4
2
6

4 Completa.

a.

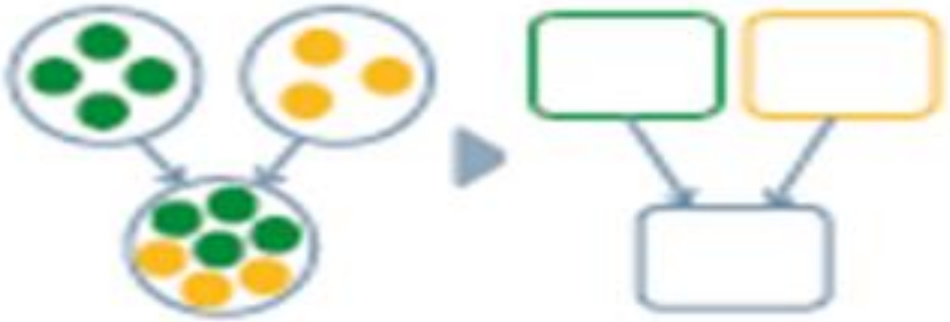

b.

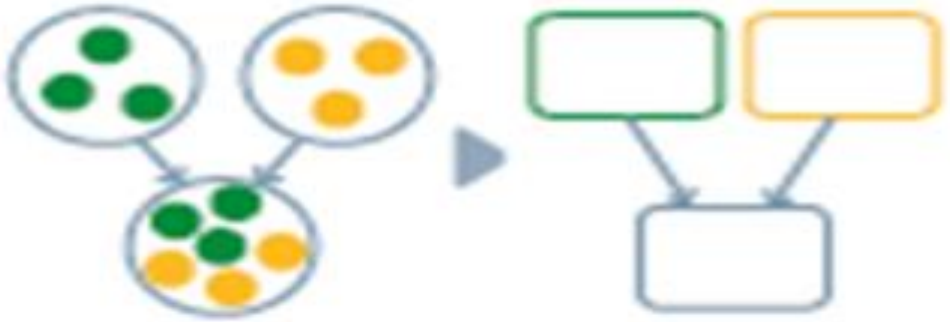

1 Compón.

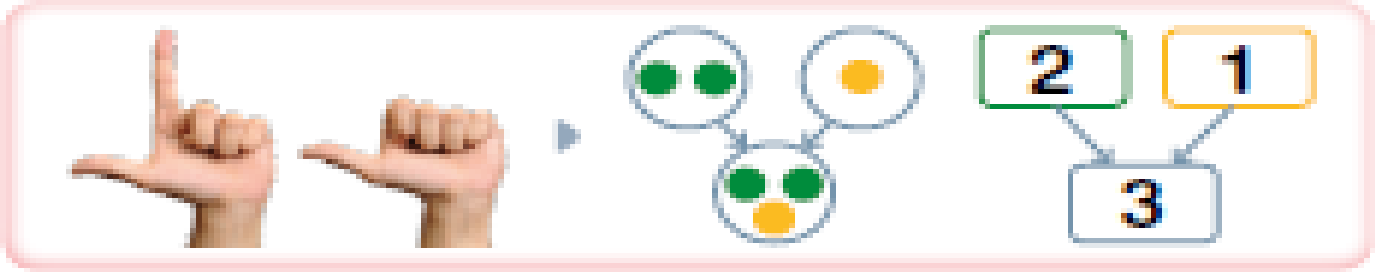

a. 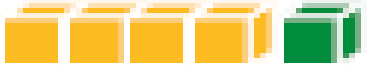

b. 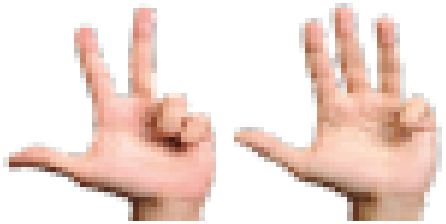

c. 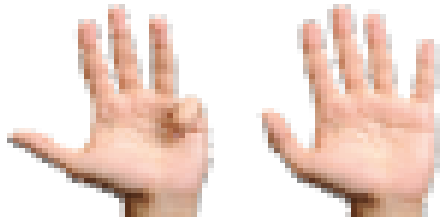

d. 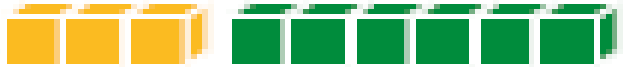

2 Descompón.

a. 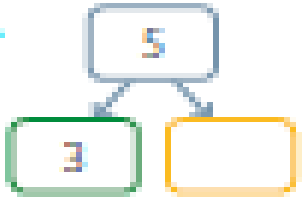

b. 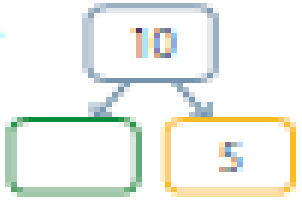

c. 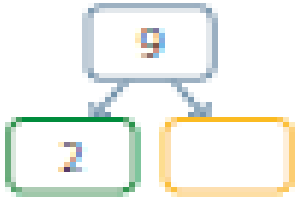

3

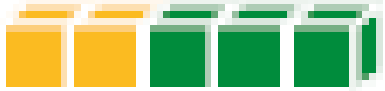

Descubre el error.

2 y 3 es 6

a. 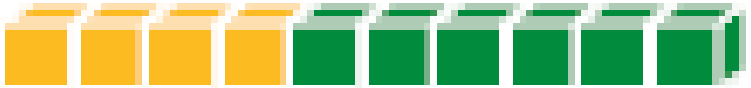

5 y 6 es 10.

b. 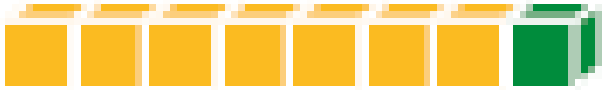

7 y 1 es 9.

c. 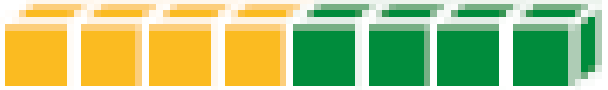

4 y 3 es 8.

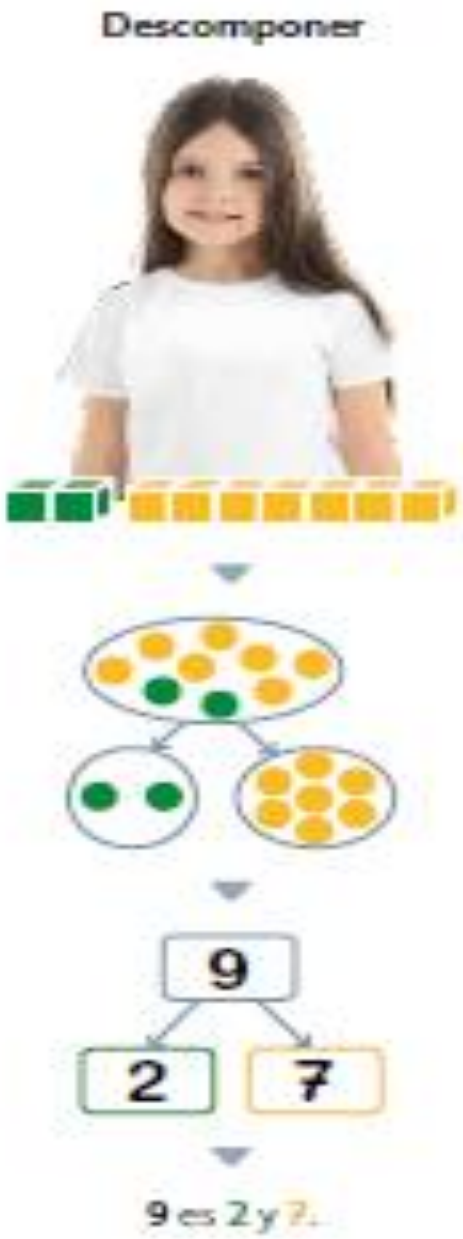
Descomponer
9
2
7
9 es 2 y 7.

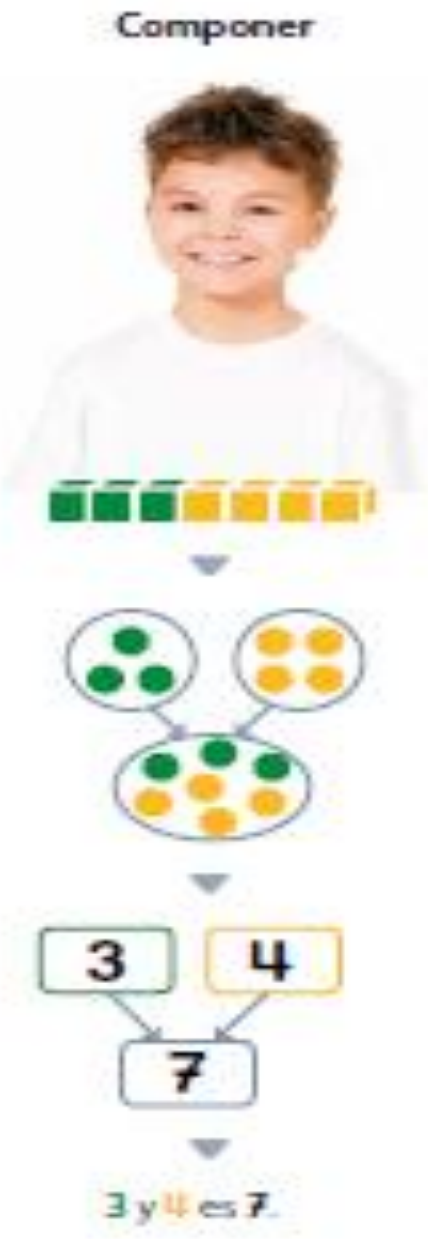
Componer
3
4
7
3 y 4 es 7.

1

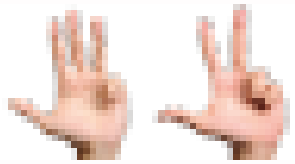

¿Qué número se forma?

▶ 4 | 7 | 8

a. 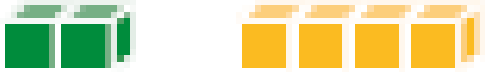

▶ 2 | 4 | 6

b. 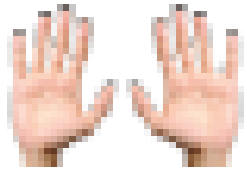

▶ 5 | 10 | 3

c. 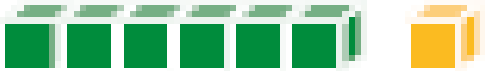

▶ 7 | 10 | 6

2 Descompón.

a. 10 → 8 | ☐

b. 5 → ☐ | 1

c. 8 → 3 | ☐

3 ¿Es correcto? Marca ✔ o ✘.

4 y 3 es 8. ✘

a. 7 es 2 y 5. ◯

b. 5 y 1 es 7. ◯

c. 10 es 6 y 4. ◯

- Elige y explica.

¡Aprendí todo!

Debo ejercitar.

Necesito ayuda.

Cuadernillo Matemática

¡Formemos números!

1 Descompón.

a.

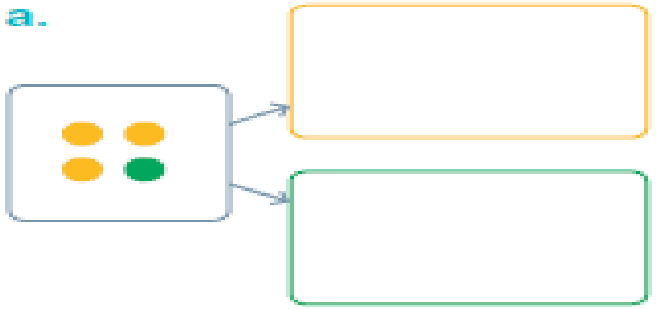

c.

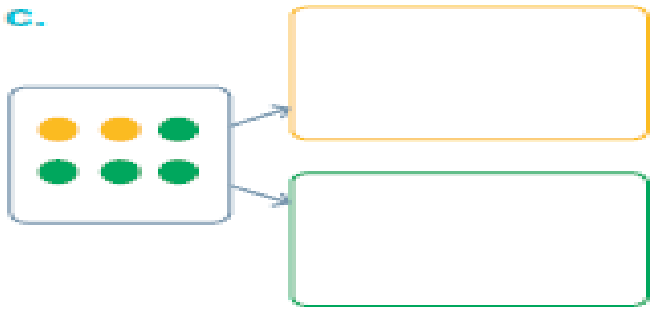

b.

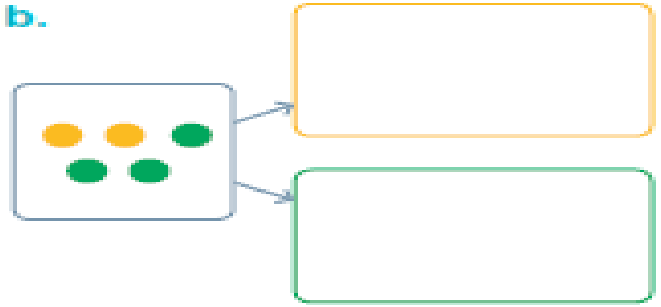

d.

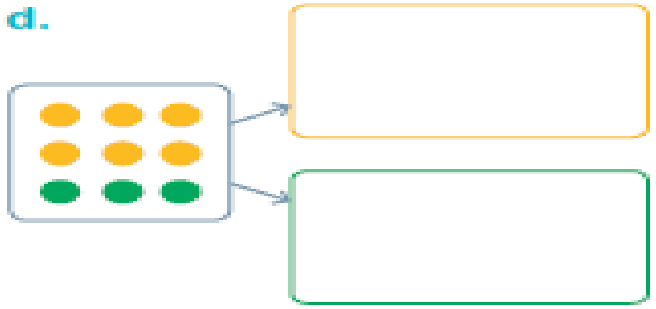

2

a.

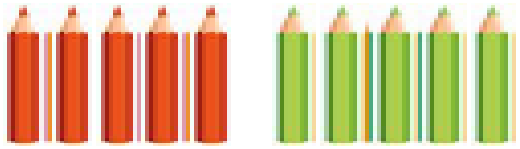

y es

b.

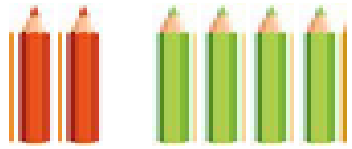

y es

Cuadernillo Matemática

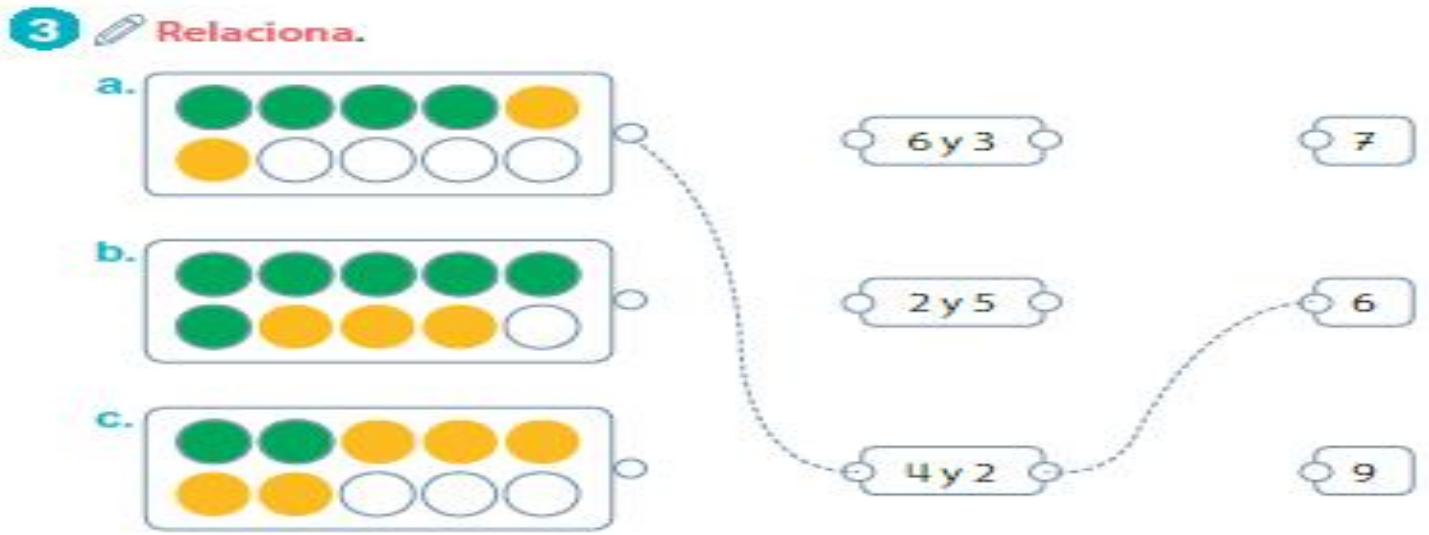

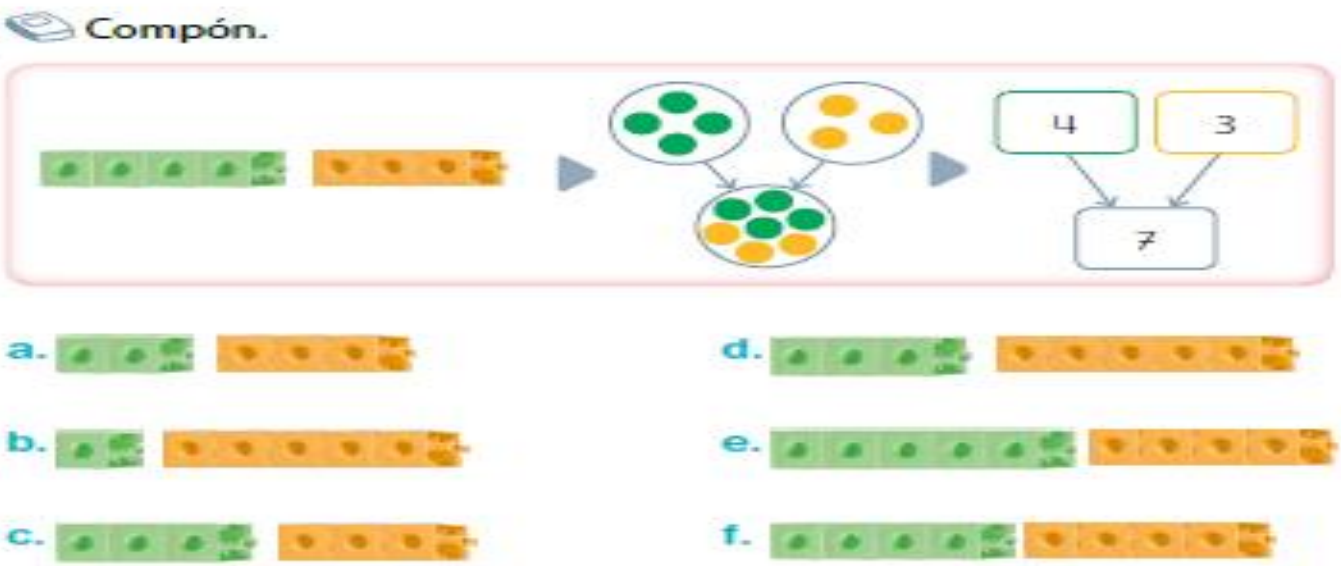

5

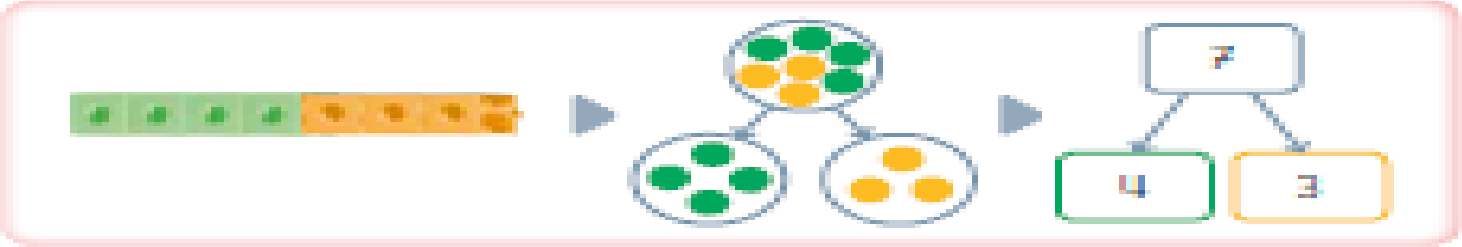

Descompón.

a. 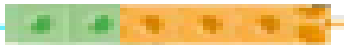

b. 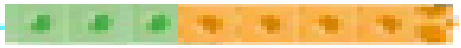

c. 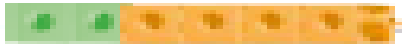

d. 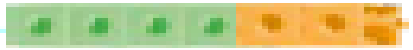

e. 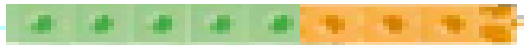

f. 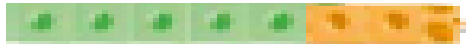

6 ¿Es correcto?

a.

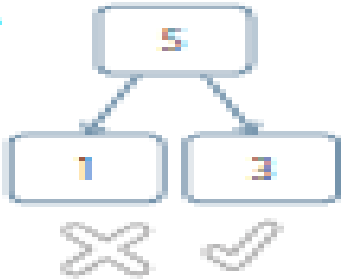

b.

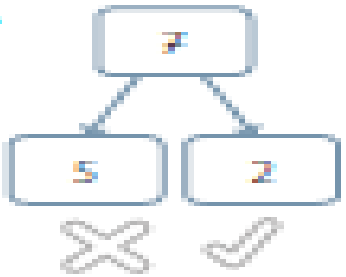

c.

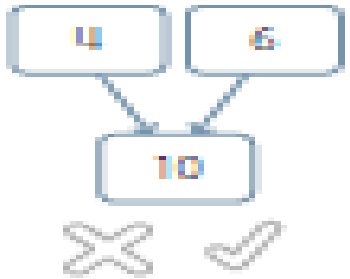

d.

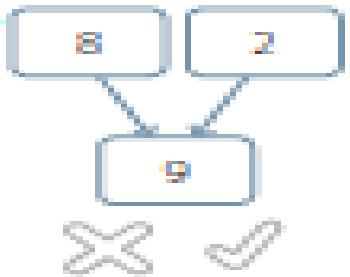

Cuadernillo Matemática

¿Cómo vas?

1

a.

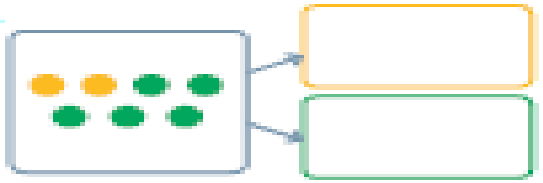

b.

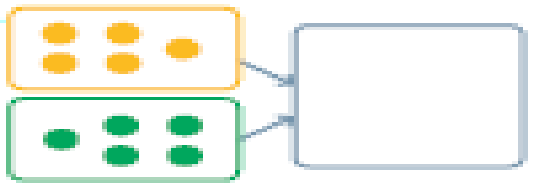

2

a. 3 2 ☐

b. 9 3 ☐

c. 4 3 ☐

d. ☐ 1 5

e. ☐ 6 10

f. 8 ☐ ☐

8

- **Elige y explica.**

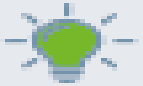

¡Todas ✓!

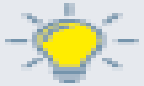

Algunas ✗.

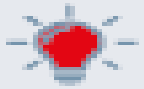

Pocas ✓.

CIERRE

*¿Cómo se podían descomponer los números?

¿Les fue difícil poder realizar los ejercicios?

*¿Qué es lo que me falta para seguir mejorando?

DESPEDIDA

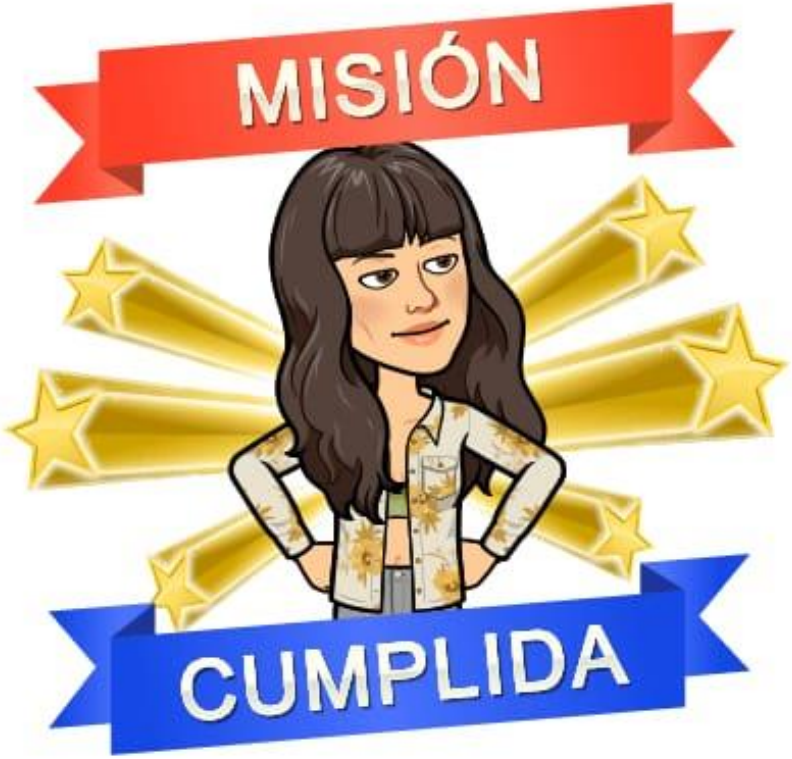

EXCELENTE

NOS VEMOS LA PROXIMA CLASE

SALUDOS VIRTUALES